ECE 2210 Exam 3 given: Spring 16

1.

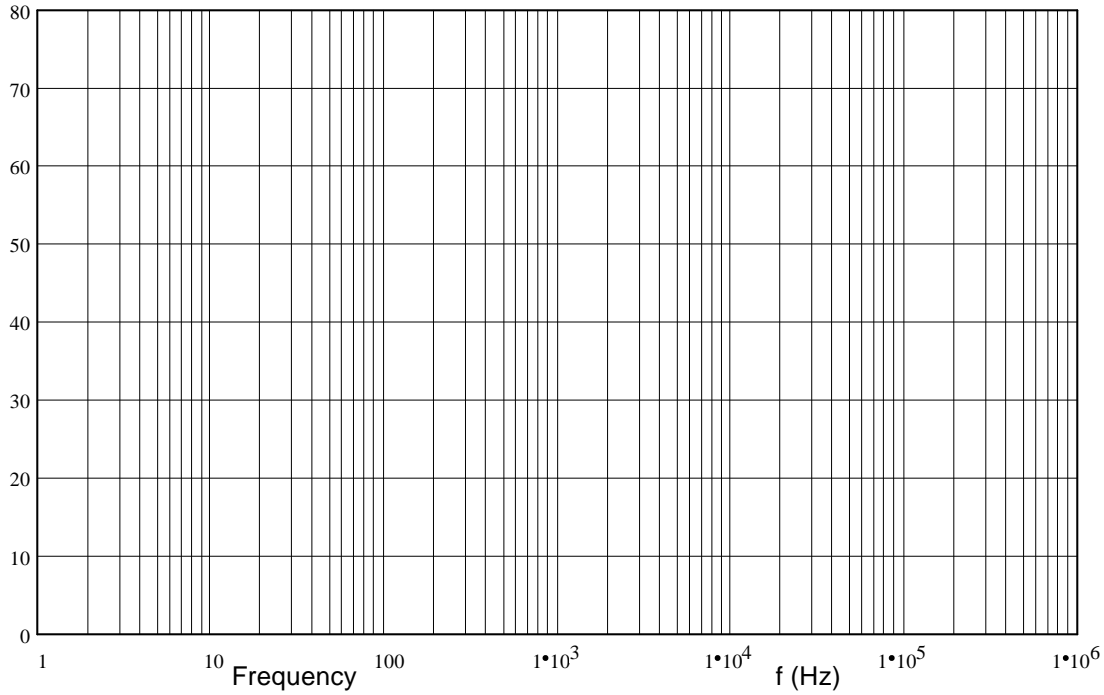

(22 pts) a) Draw the asymptotic Bode plot (the straight-line approximation) of the transfer function below. Accurately draw it on the graph provided.

   You must show and use the method from the class notes to get the Bode plot. That is, show things like the corner frequency(ies) , the approximations of the transfer function in each frequency region, calculations of dB, etc..

$$H(f) := \frac{(1000 \cdot j \cdot f + 20000 \cdot Hz)}{j \cdot f \cdot \left(20 + \frac{j \cdot f}{2 \cdot kHz}\right)}$$

Magnitude plot

$|H(f)|$ dB

Straight-line approximation ____

Actual _ _ _ _

b) The asymptotic Bode plot is not exact. Using a dotted line, sketch the actual magnitude of the transfer function $|H(f)|$ on the plot above. Indicate the point(s) where the difference between the two lines is the biggest (draw arrow(s)) and write down the actual magnitude(s) at that (those) point(s).

___ / 22

2.

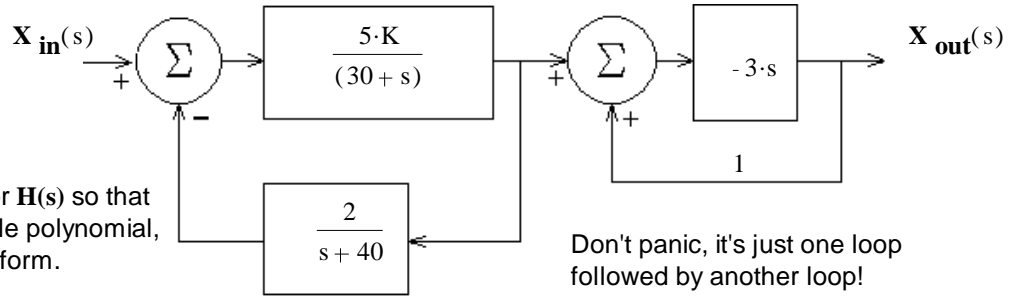

(24 pts) a) A feedback system is shown in the figure. What is the transfer function of the whole system, with feedback.

$$\mathbf{H}(s) = \frac{\mathbf{X}_{\mathbf{out}}(s)}{\mathbf{X}_{\mathbf{in}}(s)} = ?$$

SHOW YOUR WORK
Simplify your expression for **H(s)** so that the denominator is a simple polynomial, or better still, in a factored form.

Don't panic, it's just one loop followed by another loop!

b) Find the value of K to make the transfer function of the first loop critically damped.

c) Does the transfer function have a zero? Answer no or find the s value of the zero(s).

d) Does the transfer function have a pole that doesn't depend on K? Answer no or find the s value of that pole.

3.

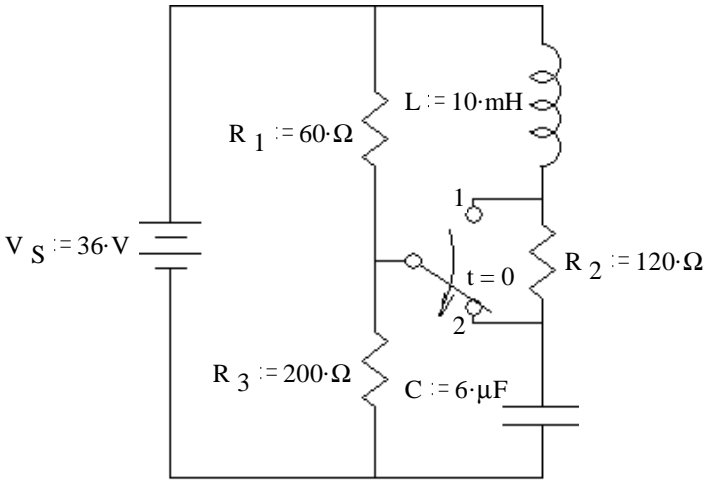

(34 pts) The switch has been up in position 1 for a long time and is switched down to postion 2 (as shown) at time $t = 0$.

   SHOW YOUR WORK, no credit for guesses!

   a) What are the final conditions of i_L and the v_C?
      $i_L(\infty) = ?$ $v_C(\infty) = ?$

   b) Find the initial condition and initial slope of i_L that you would need to have in order to find all the constants in $i_L(t)$. Don't find $i_L(t)$ or it's constants, just the initial conditions.

      just before $t = 0$

c) Find the initial condition and initial slope of v_C that you would need to have in order to find all the constants in $v_C(t)$. Don't find $v_C(t)$ or it's constants, just the initial conditions.

Answers

1. a), b)

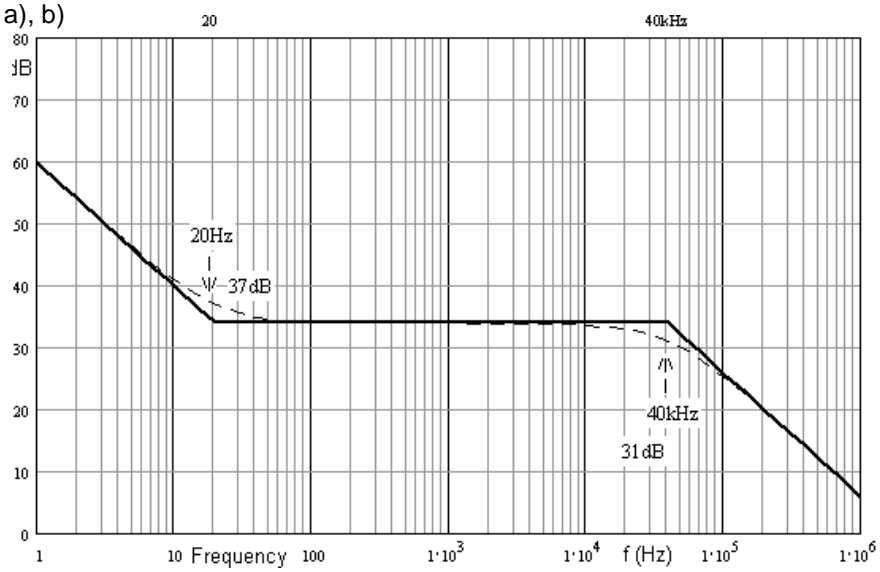

2. a) $\dfrac{-15\cdot K\cdot s\cdot(s+40)}{\left(s^2+70\cdot s+1200+10\cdot K\right)\cdot(1+3\cdot s)}$

   b) 2.5 c) $0 \quad -40$ d) $-\dfrac{1}{3}$

3. a) $50\cdot mA \quad 30\cdot V$

   b) $180\cdot mA \quad -2160\cdot\dfrac{A}{sec}$

   c) $36\cdot V \quad 0\cdot\dfrac{V}{sec}$

4. a) $20\cdot mA \quad 5\cdot mA \quad 50\cdot mA \quad 35\cdot mA$

   b) yes $35mA > 0$

   c) yes $0.3V < 0.7V$

4.

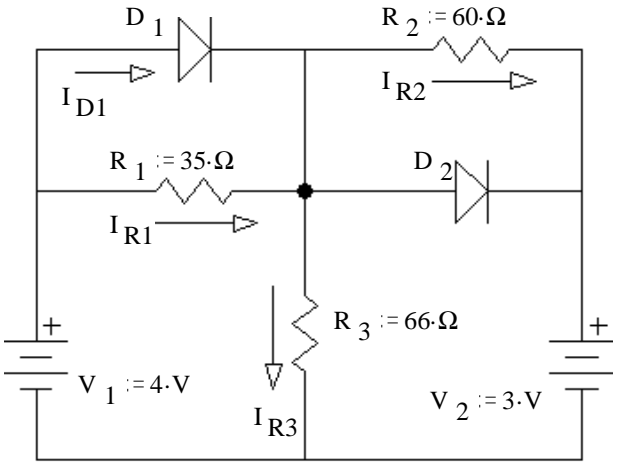

(20 pts) Assume that diode D_1 does conduct.
Assume that diode D_2 does NOT conduct.

a) Find I_{R1}, I_{R2}, I_{R3}, & I_{D1} based on these assumptions. Stick with these assumptions even if your answers come out absurd.

I_{R1} = _____

I_{R2} = _____

I_{R3} = _____

I_{D1} = _____

b) Was the assumption about D_1 correct? yes no
(circle one)

How do you know? (Specifically show a value which is or is not within a correct range.)

c) Was the assumption about D_2 correct? yes no How do you know?
(circle one)

_____ / 20